WORKSHEET WORLD

Tall And Short Worksheet

Name : .....

Class : .....

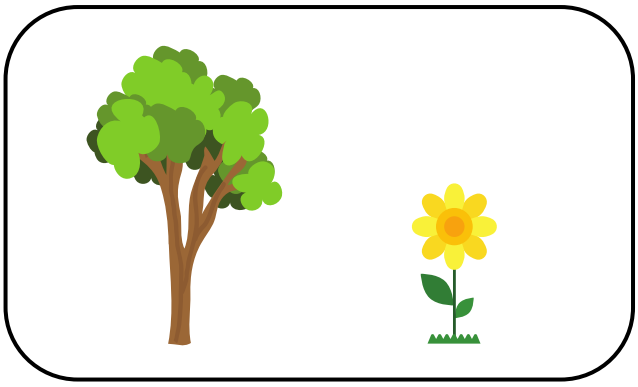

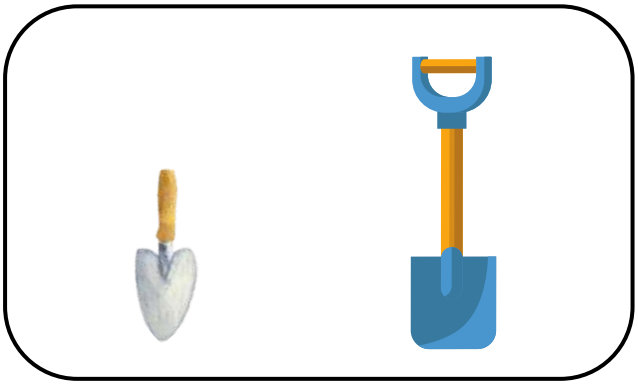

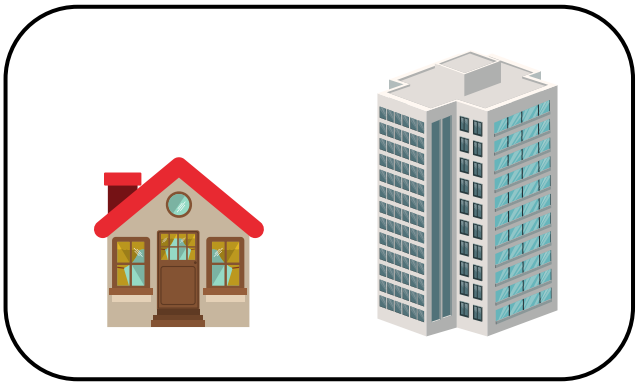

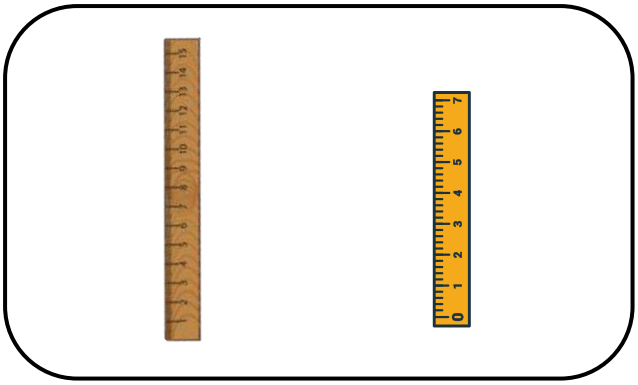

Instruction: Observe the given sets of picture. Mark the one that is shorter in each set.

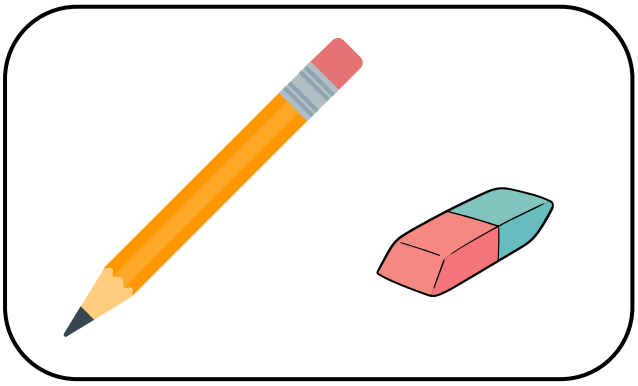

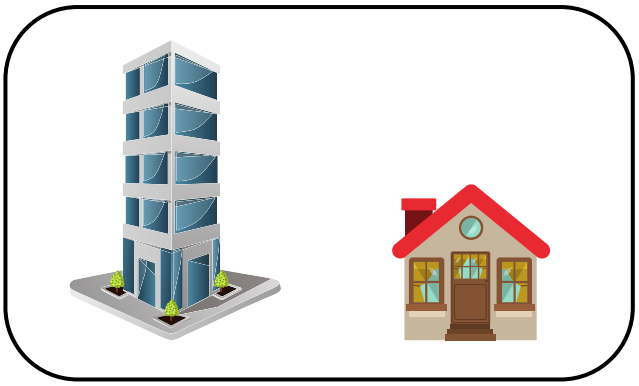

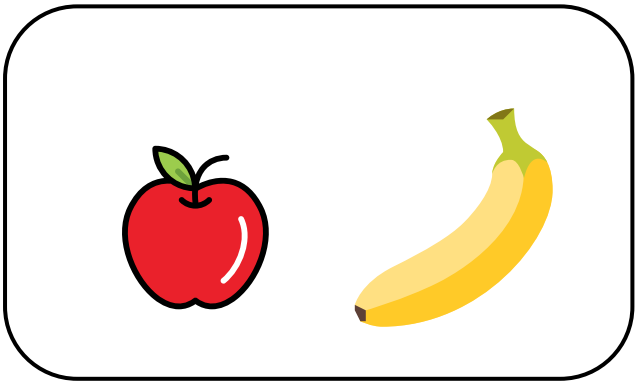

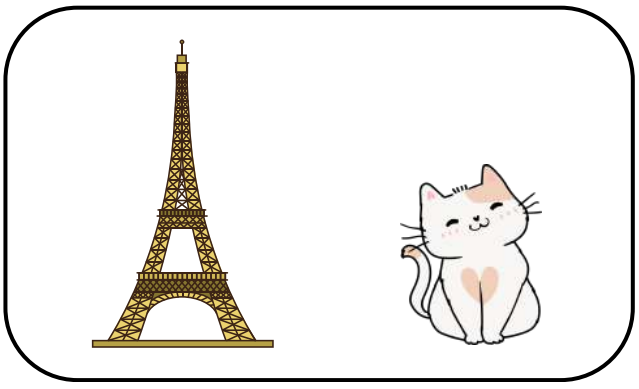

Instruction: Observe the given sets of picture. Mark the one that is taller in each set.