WORKSHEET WORLD

Time Worksheet (Class 4)

Name : .....

Class : .....

Instruction: Write the times shown on the clocks.

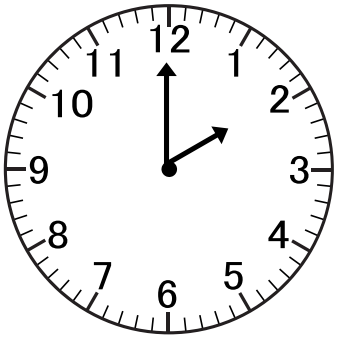

1. _____

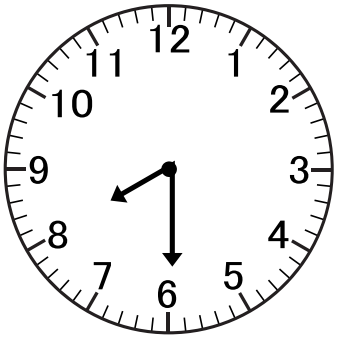

2. _____

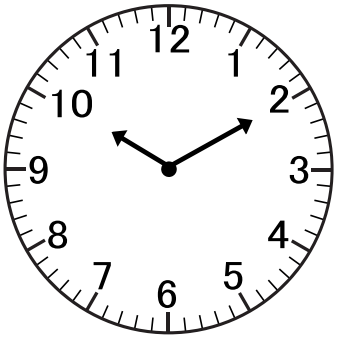

3. _____

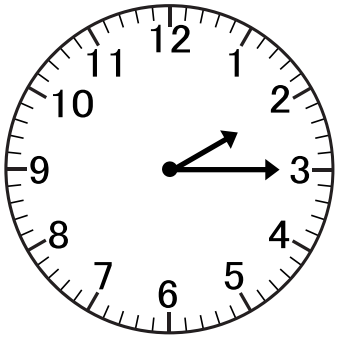

4. _____

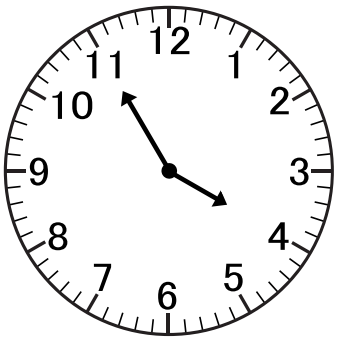

5. _____

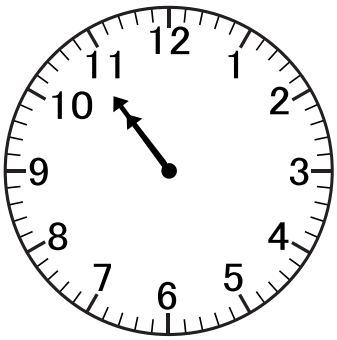

6. _____

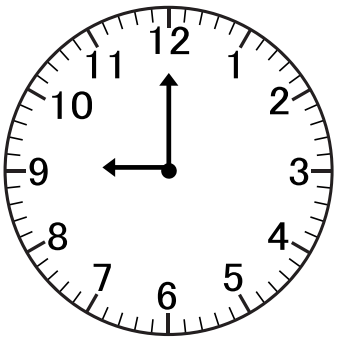

7. _____

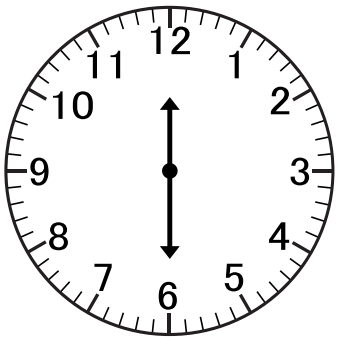

8. _____

Instruction: Draw hands on the clocks to show the times.

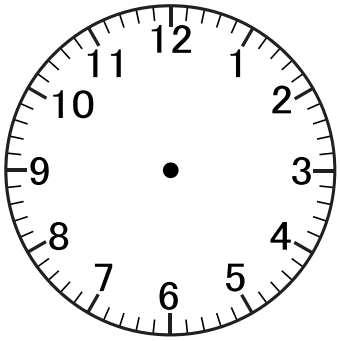

9. 9:25

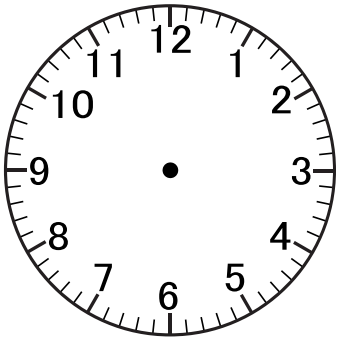

10. 6:30

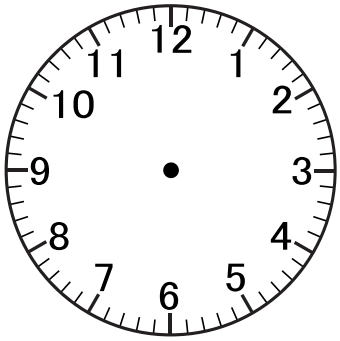

11. 12:05

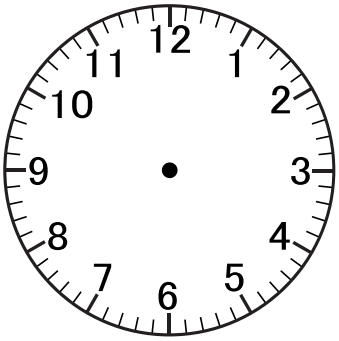

12. 4:35